2023 AMC 10B

Dr. Fang

The problems in the AMC-Series Contests are copyrighted by American Mathematics Competitions at Mathematical Association of America (www.maa.org).

Question 1

Not yet answered

Points out of 6

Mrs. Jones is pouring orange juice into four identical glasses for her four sons. She fills the first three glasses completely but runs out of juice when the fourth glass is only $\frac{1}{3}$ full. What fraction of a glass must Mrs. Jones pour from each of the first three glasses into the fourth glass so that all four glasses will have the same amount of juice?

$\textbf{(A)}\ \frac{1}{12} \qquad \textbf{(B)}\ \frac{1}{4} \qquad \textbf{(C)}\ \frac{1}{6} \qquad \textbf{(D)}\ \frac{1}{8} \qquad \textbf{(E)}\ \frac{2}{9}$

Select one:

- A
- B
- C
- D
- E
- **Leave blank (1.5 points)**

Question 2

Not yet answered

Points out of 6

Carlos went to a sports store to buy running shoes. Running shoes were on sale, with prices reduced by 20% on every pair of shoes. Carlos also knew that he had to pay a 7.5% sales tax on the discounted price. He had $\$43$. What is the original (before discount) price of the most expensive shoes he could afford to buy?

$\textbf{(A)}\ \$46 \qquad \textbf{(B)}\ \$50 \qquad \textbf{(C)}\ \$48 \qquad \textbf{(D)}\ \$47 \qquad \textbf{(E)}\ \$49$

Select one:

- A
- B
- C
- D
- E
- **Leave blank (1.5 points)**

Dr. Fang

Question 3

Not yet answered

Points out of 6

A $3-4-5$ right triangle is inscribed in circle A, and a $5-12-13$ right triangle is inscribed in circle B. What is the ratio of the area of circle A to the area of circle B?

$\textbf{(A)}\ \frac{9}{25} \qquad \textbf{(B)}\ \frac{1}{9} \qquad \textbf{(C)}\ \frac{1}{5} \qquad \textbf{(D)}\ \frac{25}{169} \qquad \textbf{(E)}\ \frac{4}{25}$

Select one:

- A
- B
- C
- D
- E
- **Leave blank (1.5 points)**

Question 4

Not yet answered

Points out of 6

Jackson's paintbrush makes a narrow strip with a width of 6.5 millimeters. Jackson has enough paint to make a strip 25 meters long. How many square centimeters of paper could Jackson cover with paint?

$\textbf{(A)}\ 162,500 \qquad \textbf{(B)}\ 162.5 \qquad \textbf{(C)}\ 1,625 \qquad \textbf{(D)}\ 1,625,000 \qquad \textbf{(E)}\ 16,250$

Select one:

- A
- B
- C
- D
- E
- **Leave blank (1.5 points)**

Dr. Fang

Question 5

Not yet answered

Points out of 6

Maddy and Lara see a list of numbers written on a blackboard. Maddy adds 3 to each number in the list and finds that the sum of her new numbers is 45. Lara multiplies each number in the list by 3 and finds that the sum of her new numbers is also 45. How many numbers are written on the blackboard?

$\textbf{(A)}\ 10 \qquad \textbf{(B)}\ 5 \qquad \textbf{(C)}\ 6 \qquad \textbf{(D)}\ 8 \qquad \textbf{(E)}\ 9$

Select one:

- A
- B
- C
- D
- E
- **Leave blank (1.5 points)**

Question 6

Not yet answered

Points out of 6

Let $L_1 = 1$, $L_2 = 3$, and $L_{n+2} = L_{n+1} + L_n$ for $n \geq 1$. How many terms in the sequence $L_1, L_2, L_3, \ldots, L_{2023}$ are even?

$\textbf{(A)}\ 673 \qquad \textbf{(B)}674 \qquad \textbf{(C)}\ 675 \qquad \textbf{(D)}\ 1010 \qquad \textbf{(E)}\ 1011$

Select one:

- A
- B
- C
- D
- E
- **Leave blank (1.5 points)**

Dr. Fang

Question 7

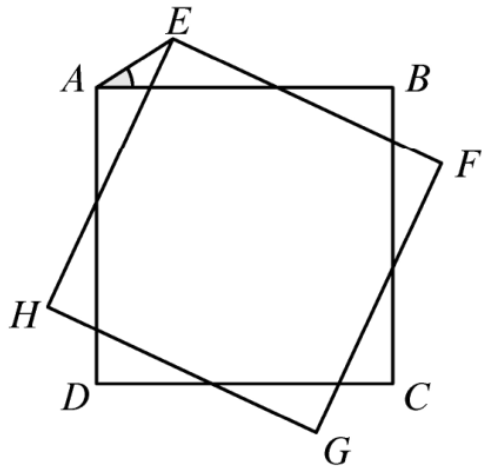

Not yet answered

Points out of 6

Square $ABCD$ is rotated 20° clockwise about its center to obtain square $EFGH$, as shown below. What is the degree measure of $\angle EAB$?

$\textbf{(A)}\ 24^\circ \qquad \textbf{(B)}\ 35^\circ \qquad \textbf{(C)}\ 30^\circ \qquad \textbf{(D)}\ 32^\circ \qquad \textbf{(E)}\ 20^\circ$

Select one:

- A
- B
- C
- D
- E
- **Leave blank (1.5 points)**

Question 8

Not yet answered

Points out of 6

What is the units digit of $2022^{2023} + 2023^{2022}$?

$\textbf{(A)}\ 7 \qquad \textbf{(B)}\ 1 \qquad \text{(C)}\ 9 \qquad \text{(D)}\ 5 \qquad \text{(E)}\ 3$

Select one:

- A
- B
- C
- D
- E
- **Leave blank (1.5 points)**

Dr. Fang

Question 9

Not yet answered

Points out of 6

The numbers 16 and 25 are a pair of consecutive positive squares whose difference is 9. How many pairs of consecutive positive perfect squares have a difference of less than or equal to 2023?

$\textbf{(A)}\ 674 \qquad \textbf{(B)}\ 1011 \qquad \textbf{(C)}\ 1010 \qquad \textbf{(D)}\ 2019 \qquad \textbf{(E)}\ 2017$

Select one:

- **A**
- **B**
- **C**
- **D**
- **E**
- **Leave blank (1.5 points)**

Question 10

Not yet answered

Points out of 6

You are playing a game. A 2×1 rectangle covers two adjacent squares (oriented either horizontally or vertically) of a 3×3 grid of squares, but you are not told which two squares are covered. Your goal is to find at least one square that is covered by the rectangle. A "turn" consists of you guessing a square, after which you are told whether that square is covered by the hidden rectangle. What is the minimum number of turns you need to ensure that at least one of your guessed squares is covered by the rectangle?

$\textbf{(A)}\ 3 \qquad \textbf{(B)}\ 5 \qquad \text{(C)}\ 4 \qquad \text{(D)}\ 8 \qquad \text{(E)}\ 6$

Select one:

- **A**
- **B**
- **C**
- **D**
- **E**
- **Leave blank (1.5 points)**

Dr. Fang

Question 11

Not yet answered

Points out of 6

Suzanne went to the bank and withdrew $\$800$. The teller gave her this amount using $\$20$ bills, $\$50$ bills, and $\$100$ bills, with at least one of each denomination. How many different collections of bills could Suzanne have received?

$\textbf{(A)}\ 45 \qquad \textbf{(B)}\ 21 \qquad \text{(C)}\ 36 \qquad \text{(D)}\ 28 \qquad \text{(E)}\ 32$

Select one:

- A
- B
- C
- D
- E
- **Leave blank (1.5 points)**

Question 12

Not yet answered

Points out of 6

When the roots of the polynomial

$$P(x) = (x-1)^1(x-2)^2(x-3)^3\cdots(x-10)^{10}$$

are removed from the number line, what remains is the union of 11 disjoint open intervals. On how many of these intervals is $P(x)$ positive?

$\textbf{(A)}\ 3 \qquad \textbf{(B)}\ 7 \qquad \text{(C)}\ 6 \qquad \text{(D)}\ 4 \qquad \text{(E)}\ 5$

Select one:

- A
- B
- C
- D
- E
- **Leave blank (1.5 points)**

Dr. Fang

Question 13

Not yet answered

Points out of 6

What is the area of the region in the coordinate plane defined by

$$||x|-1|+||y|-1| \leq 1?$$

$\textbf{(A)}\ 2 \qquad \textbf{(B)}\ 8 \qquad \textbf{(C)}\ 4 \qquad \textbf{(D)}\ 15 \qquad \textbf{(E)}\ 12$

Select one:

- A
- B
- C
- D
- E
- **Leave blank (1.5 points)**

Question 14

Not yet answered

Points out of 6

How many ordered pairs of integers (m, n) satisfy the equation $m^2+mn+n^2=m^2n^2$?

$\textbf{(A)}\ 7 \qquad \textbf{(B)}\ 1 \qquad \textbf{(C)}\ 3 \qquad \textbf{(D)}\ 6 \qquad \textbf{(E)}\ 5$

Select one:

- A
- B
- C
- D
- E
- **Leave blank (1.5 points)**

Question 15

Not yet answered

Points out of 6

What is the least positive integer m such that $m \cdot 2! \cdot 3! \cdot 4! \cdot 5! \ldots 16!$ is a perfect square?

$\textbf{(A)}\ 30 \qquad \textbf{(B)}\ 30030 \qquad \textbf{(C)}\ 70 \qquad \textbf{(D)}\ 1430 \qquad \textbf{(E)}\ 1001$

Select one:

- A
- B
- C
- D
- E
- **Leave blank (1.5 points)**

Dr. Fang

Question 16

Not yet answered

Points out of 6

Define an *upno* to be a positive integer of 2 or more digits where the digits are strictly increasing moving left to right. Similarly, define a *downno* to be a positive integer of 2 or more digits where the digits are strictly decreasing moving left to right. For instance, the number 258 is an upno and 8620 is a downno. Let U equal the total number of $upnos$ and let d equal the total number of $downnos$. What is $|U - D|$?

$\textbf{(A)}\ 512 \qquad \textbf{(B)}\ 10 \qquad \textbf{(C)}\ 0 \qquad \textbf{(D)}\ 9 \qquad \textbf{(E)}\ 511$

Select one:

- A
- B
- C
- D
- E
- **Leave blank (1.5 points)**

Question 17

Not yet answered

Points out of 6

A rectangular box $\mathcal{P}$ has distinct edge lengths a, b, and c. The sum of the lengths of all 12 edges of $\mathcal{P}$ is 13, the areas of all 6 faces of $\mathcal{P}$ is $\frac{11}{2}$, and the volume of $\mathcal{P}$ is $\frac{1}{2}$. What is the length of the longest interior diagonal connecting two vertices of $\mathcal{P}$?

$\textbf{(A)}\ 2 \qquad \textbf{(B)}\ \frac{3}{8} \qquad \textbf{(C)}\ \frac{9}{8} \qquad \textbf{(D)}\ \frac{9}{4} \qquad \textbf{(E)}\ \frac{3}{2}$

Select one:

- A
- B
- C
- D
- E
- **Leave blank (1.5 points)**

Dr. Fang

Question 18

Not yet answered

Points out of 6

Suppose a, b, and c are positive integers such that

$$\frac{a}{14} + \frac{b}{15} = \frac{c}{210}.$$

Which of the following statements are necessarily true?

I. If $\gcd(a, 14) = 1$ or $\gcd(b, 15) = 1$ or both, then $\gcd(c, 210) = 1$.

II. If $\gcd(c, 210) = 1$, then $\gcd(a, 14) = 1$ or $\gcd(b, 15) = 1$ or both.

III. $\gcd(c, 210) = 1$ if and only if $\gcd(a, 14) = \gcd(b, 15) = 1$.

(A) I, II, and III **(B)** I only **(C)** I and II only

(D) III only **(E)** II and III only

Select one:

- **A**
- **B**
- **C**
- **D**
- **E**
- **Leave blank (1.5 points)**

Question 19

Not yet answered

Points out of 6

Sonya the frog chooses a point uniformly at random lying within the square $[0, 6] \times [0, 6]$ in the coordinate plane and hops to that point. She then randomly chooses a distance uniformly at random from $[0, 1]$ and a direction uniformly at random from {north, south, east, west}. All he choices are independent. She now hops the distance in the chosen direction. What is the probability that she lands outside the square?

(A) $\frac{1}{6}$ **(B)** $\frac{1}{12}$ **(C)** $\frac{1}{4}$ **(D)** $\frac{1}{10}$ **(E)** $\frac{1}{9}$

Select one:

- **A**
- **B**
- **C**
- **D**
- **E**
- **Leave blank (1.5 points)**

Dr. Fang

Question 20

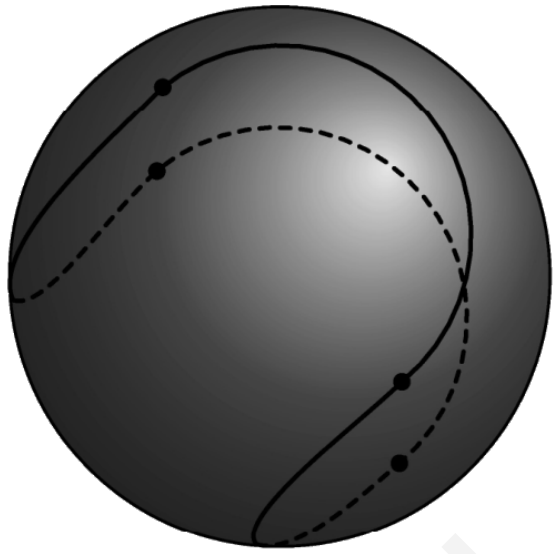

Not yet answered

Points out of 6

Four congruent semicircles are drawn on the surface of a sphere with radius 2, as shown, creating a close curve that divides the surface into two congruent regions. The length of the curve is $\pi\sqrt{n}$. What is n?

$\textbf{(A)}\ 32 \qquad \textbf{(B)}\ 12 \qquad \textbf{(C)}\ 48 \qquad \textbf{(D)}\ 36 \qquad \textbf{(E)}\ 27$

Select one:

- A
- B
- C
- D
- E
- **Leave blank (1.5 points)**

Question 21

Not yet answered

Points out of 6

Each of 2023 balls is randomly placed into one of 3 bins. Which of the following is closest to the probability that each of the bins will contain an odd number of balls?

$\textbf{(A)}\ \frac{2}{3} \qquad \textbf{(B)}\ \frac{3}{10} \qquad \textbf{(C)}\ \frac{1}{2} \qquad \textbf{(D)}\ \frac{1}{3} \qquad \textbf{(E)}\ \frac{1}{4}$

Select one:

- A
- B
- C
- D
- E
- **Leave blank (1.5 points)**

Dr. Fang

Question 22

Not yet answered

Points out of 6

How many distinct values of x satisfy $\lfloor x \rfloor^2 - 3x + 2 = 0$, where $\lfloor x \rfloor$ denotes the largest integer less than or equal to x?

$\textbf{(A)}$ an infinite number $\quad \textbf{(B)}\ 4 \quad \textbf{(C)}\ 2 \quad \textbf{(D)}\ 3 \quad \textbf{(E)}\ 0$

Select one:

- A
- B
- C
- D
- E
- **Leave blank (1.5 points)**

Question 23

Not yet answered

Points out of 6

An arithmetic sequence of positive integers has $n \geq 3$ terms, initial term a, and common difference $d \geq 1$. Carl wrote down all the terms in this sequence correctly except for one term, which was off by 1. The sum of the terms he wrote was 222. What is $a + d + n$?

$\textbf{(A)}\ 24 \quad \textbf{(B)}\ 20 \quad \textbf{(C)}\ 22 \quad \textbf{(D)}\ 28 \quad \textbf{(E)}\ 26$

Select one:

- A
- B
- C
- D
- E
- **Leave blank (1.5 points)**

Question 24

Not yet answered

Points out of 6

What is the perimeter of the boundary of the region consisting of all points which can be expressed as $(2u - 3w, v + 4w)$ with $0 \leq u \leq 1$, $0 \leq v \leq 1$, and $0 \leq w \leq 1$?

$\textbf{(A)}\ 10\sqrt{3} \quad \textbf{(B)}\ 10 \quad \textbf{(C)}\ 12 \quad \textbf{(D)}\ 18 \quad \textbf{(E)}\ 16$

Select one:

- A
- B
- C
- D
- E
- **Leave blank (1.5 points)**

Dr. Fang

Question 25

Not yet answered

Points out of 6

A regular pentagon with area $\sqrt{5}+1$ is printed on paper and cut out. The five vertices of the pentagon are folded into the center of the pentagon, creating a smaller pentagon. What is the area of the new pentagon?

$\textbf{(A)}\ 4-\sqrt{5} \qquad \textbf{(B)}\ \sqrt{5}-1 \qquad \textbf{(C)}\ 8-3\sqrt{5}$

$\textbf{(D)}\ \dfrac{\sqrt{5}+1}{2} \qquad \textbf{(E)}\ \dfrac{2+\sqrt{5}}{3}$

Select one:

- A
- B
- C
- D
- E
- **Leave blank (1.5 points)**

Dr. Fang